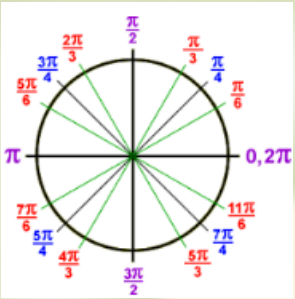

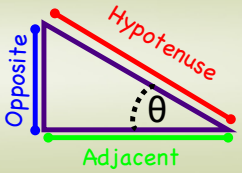

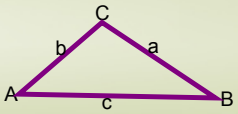

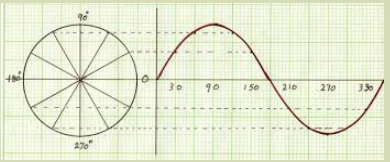

Math 1060 ~ Trigonometry

$$\sin^2 u + \cos^2 u = 1$$

$$\sin 2u = 2\sin u \cos u$$

$$\frac{a}{\sin A} = \frac{b}{\sin B} = \frac{c}{\sin C}$$

$$c^2 = a^2 + b^2 - 2ab\cos C$$

3 The Unit Circle

Learning Objectives

In this section you will:

- **Sketch oriented arcs on the Unit Circle.**
- **Determine the cosine and sine values of an angle from a point on the Unit Circle.**
- **Learn and apply the Pythagorean Identity.**
- **Apply the Reference Angle Theorem.**
- **Learn the cosine and sine values for the common angles whether in degrees or radians.**
- **Learn the signs of the cosine and sine functions in each quadrant.**

The Unit Circle (i.e. radius is 1 unit)

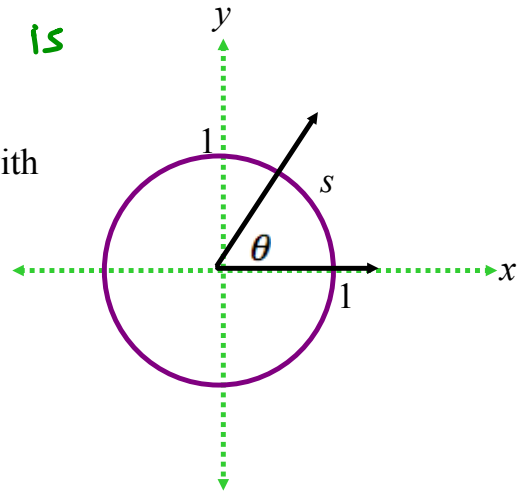

Consider the Unit Circle, $\boxed{x^2 + y^2 = 1}$, with angle θ in standard position and the corresponding arc measuring s units in length.

$\boxed{s = r\theta}$ but since $r=1$

then $s=\theta$

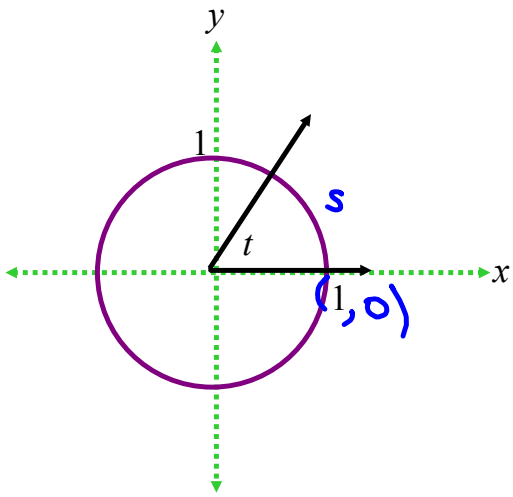

To identify real numbers with oriented angles, we "wrap" the real number line around the Unit Circle and associate to each real number t an oriented arc on the unit circle with initial point (1,0).

Ex 1: Sketch the oriented arc on the Unit Circle corresponding to each of these real numbers.

a)

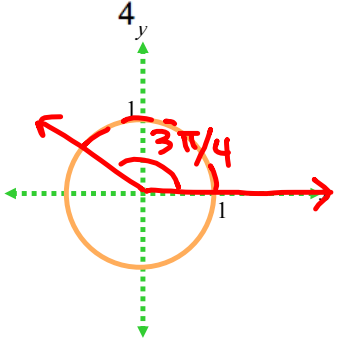

$t = \dfrac{3\pi}{4}$

b)

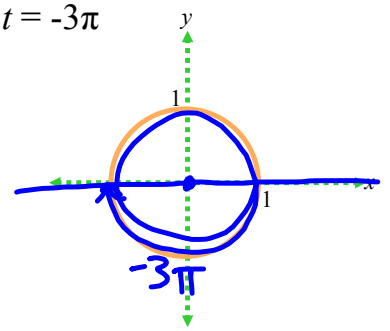

$t = -3\pi$

c)

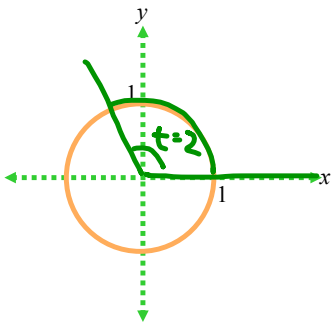

$t = 2$

d) $t = -\dfrac{\pi}{2}$

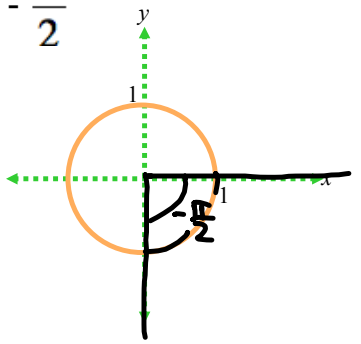

Determining the cosine and sine functions as points on the Unit Circle.

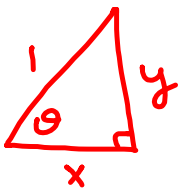

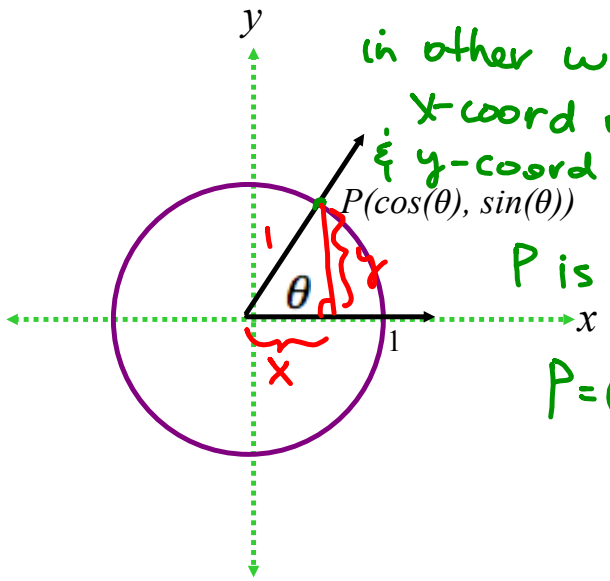

$\sin\theta = \frac{y}{1} = y$

$\cos\theta = \frac{x}{1} = x$

in other words,
x-coord of $P = \cos\theta$
& y-coord of $P = \sin\theta$

P is on unit circle

$P = (x, y)$

Ex 2:

a) Label the quadrant angles above in radians and degrees and determine the cosine and sine of each.

b) cos (-π) =

(a)

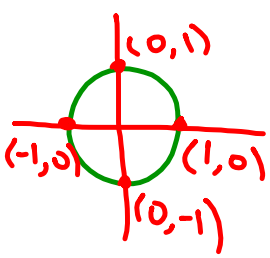

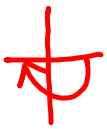

at pt (1,0) $0 = 0°$

$\sin 0 = 0$ & $\cos 0 = 1$

at pt (0,1) $\pi/2 = 90°$

$\sin\left(\frac{\pi}{2}\right) = 1$ & $\cos\left(\frac{\pi}{2}\right) = 0$

at pt (-1,0) $\pi = 180°$

$\sin(\pi) = 0$ & $\cos(\pi) = -1$

at pt (0,-1) $3\pi/2 = 270°$

$\sin\left(\frac{3\pi}{2}\right) = -1$ & $\cos\left(\frac{3\pi}{2}\right) = 0$

(b) $\cos(-\pi) = -1$

corresponds to pt (-1, 0)

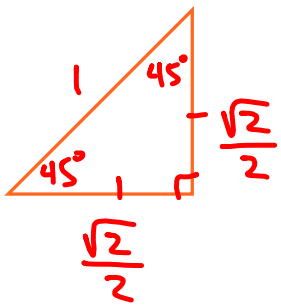

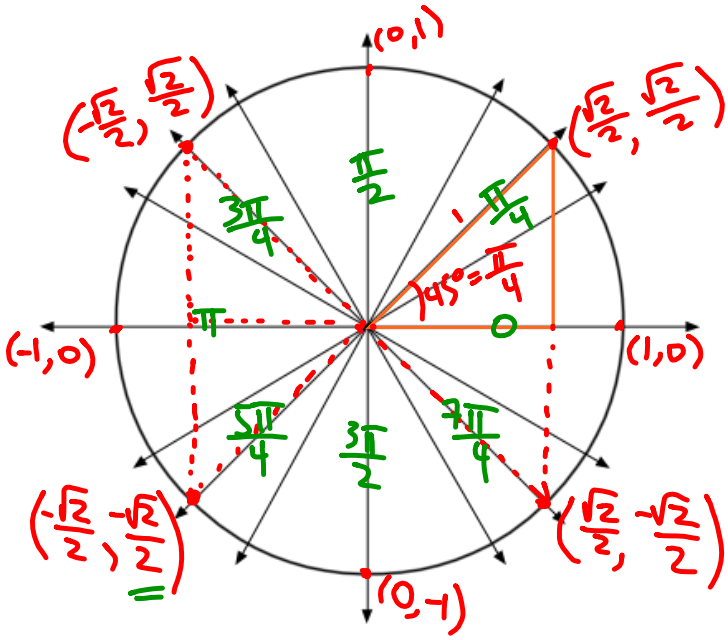

Question: If the hypotenuse of an isosceles right triangle is 1 unit, how long are each of the legs?

Ex 3:

a) On the figure above, label all the points on the Unit Circle corresponding with angles which are multiples of $\frac{\pi}{4}$.

b) $\sin\frac{5\pi}{4} = \frac{-\sqrt{2}}{2}$

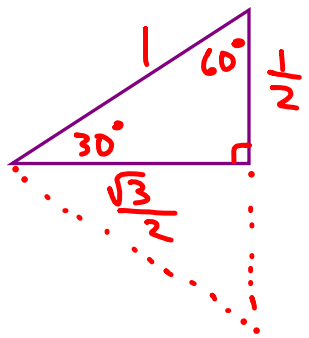

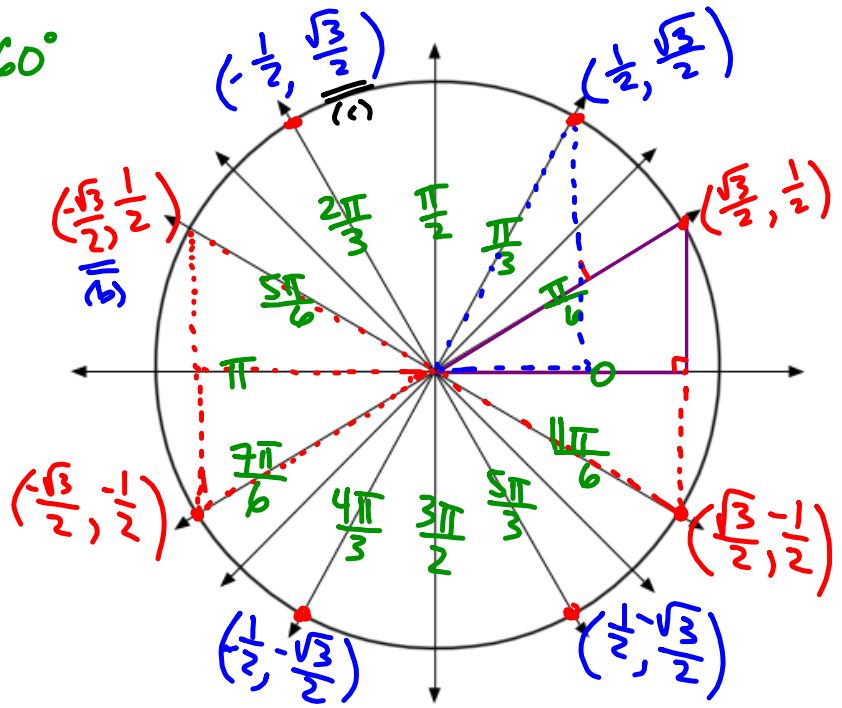

Question: If the hypotenuse of a right 30º-60º-90º triangle is 1 unit, how long are each of the legs?

$\frac{\pi}{6} = 30^\circ$, $\frac{\pi}{3} = 60^\circ$

Ex 4:

a) On the figure above, label all the points on the Unit Circle corresponding with angles which are multiples of $\frac{\pi}{6}$.

b) $\cos\frac{5\pi}{6} = \frac{-\sqrt{3}}{2}$

c) $\sin\frac{2\pi}{3} = \frac{\sqrt{3}}{2}$

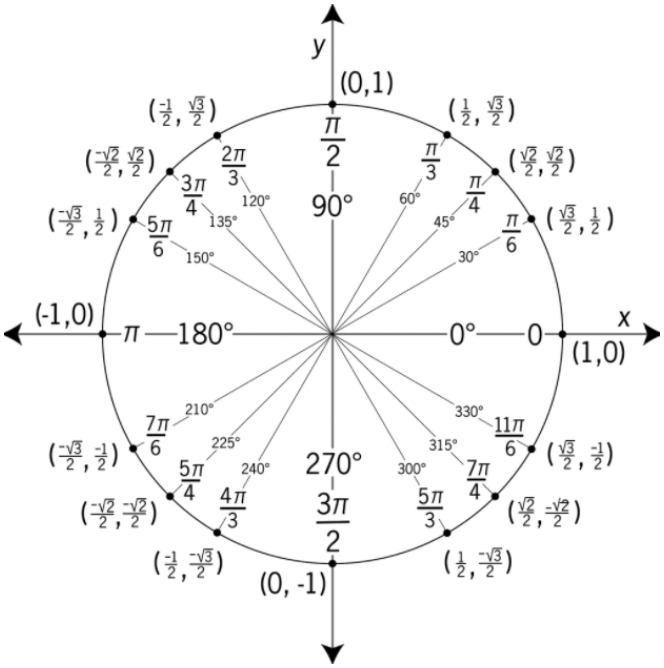

A complete Unit Circle looks like this.

Given the symmetry of the Unit Circle and The Reference Angle Theorem, you can determine cosine and sine values of these common angles readily.

<u>Reference Angle</u>

A reference angle for an angle, θ, is that angle made up of the terminal side of θ and the x-axis.

- It is always positive.
- It is always acute.

(i.e. the reference angle can be put inside a rt triangle)

Reference Angle Theorem: Suppose α is the reference angle for θ. Then $\cos\theta = \pm\cos\alpha$ and $\sin\theta = \pm\sin\alpha$, where the sign is determined by the quadrant in which the terminal side of θ lies.

Ex 5: For each of the following angles, determine the reference angle and the sine and cosine of each.

Sine and Cosine Values of Common Angles

θ degrees	θ radians	$\cos(\theta)$	$\sin(\theta)$
0°	0	1	0
30°	$\frac{\pi}{6}$	$\frac{\sqrt{3}}{2}$	$\frac{1}{2}$
45°	$\frac{\pi}{4}$	$\frac{\sqrt{2}}{2}$	$\frac{\sqrt{2}}{2}$
60°	$\frac{\pi}{3}$	$\frac{1}{2}$	$\frac{\sqrt{3}}{2}$
90°	$\frac{\pi}{2}$	0	1

a)

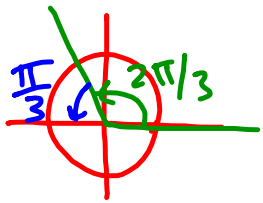

$\frac{2\pi}{3}$

ref. angle

$\alpha = \pi - \frac{2\pi}{3} = \frac{\pi}{3}$

$\cos\left(\frac{2\pi}{3}\right) = -\frac{1}{2}$, $\sin\left(\frac{2\pi}{3}\right) = \frac{\sqrt{3}}{2}$

b)

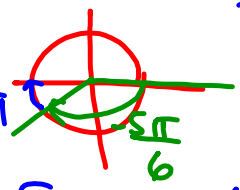

$-\frac{5\pi}{6}$

$\alpha = \frac{\pi}{6} = -\frac{5\pi}{6} + \pi$

$\cos\left(-\frac{5\pi}{6}\right) = -\frac{\sqrt{3}}{2}$ $\sin\left(-\frac{5\pi}{6}\right) = -\frac{1}{2}$

c)

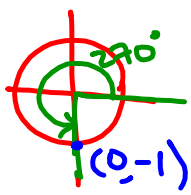

270º

no ref. angle

$\cos(270°) = 0$ $\sin(270°) = -1$

d)

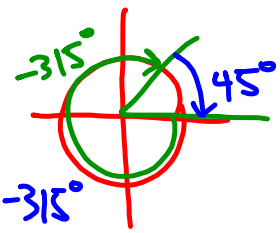

-315º

$\alpha = 45°$

$= 360° + -315°$

$\cos(-315°) = \frac{\sqrt{2}}{2}$

$\sin(-315°) = \frac{\sqrt{2}}{2}$

The Pythagorean Identity

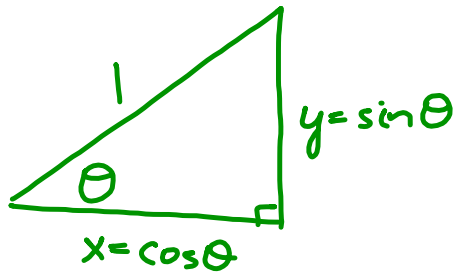

For any angle, θ, $\boxed{\cos^2\theta + \sin^2\theta = 1}$.

identity: true for any value of θ.

Ex 6: Using the given information about θ, find the indicated value.

a)

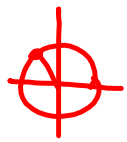

If θ is a second quadrant angle, such that $\sin\theta = \frac{3}{4}$, find $\cos\theta$.

$\sin^2\theta + \cos^2\theta = 1$

$\left(\frac{3}{4}\right)^2 + \cos^2\theta = 1$

$\frac{9}{16} + \cos^2\theta = 1$

$\cos^2\theta = \frac{7}{16} \Rightarrow \cos\theta = \frac{\pm\sqrt{7}}{4}$ $\boxed{\cos\theta = \frac{-\sqrt{7}}{4}}$ in Q2

note: $\sin^2\theta = (\sin\theta)^2$

b)

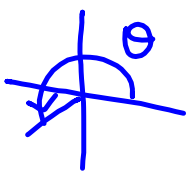

If θ is between π and $\frac{3\pi}{2}$ and $\cos\theta = -\frac{1}{2}$, find $\sin\theta$.

cosθ and sinθ are both negative.

$\left(-\frac{1}{2}\right)^2 + \sin^2\theta = 1$

$\frac{1}{4} + \sin^2\theta = 1$

$\sin^2\theta = \frac{3}{4}$

$\Rightarrow \boxed{\sin\theta = \frac{-\sqrt{3}}{2}}$

c) If $\sin\theta = 1$, find $\cos\theta$.

① 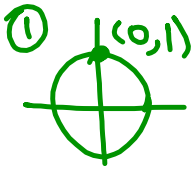

$\Rightarrow \cos\theta = 0$

② use Pyth. Id.

$1^2 + \cos^2\theta = 1$

$\cos^2\theta = 0$

$\boxed{\cos\theta = 0}$