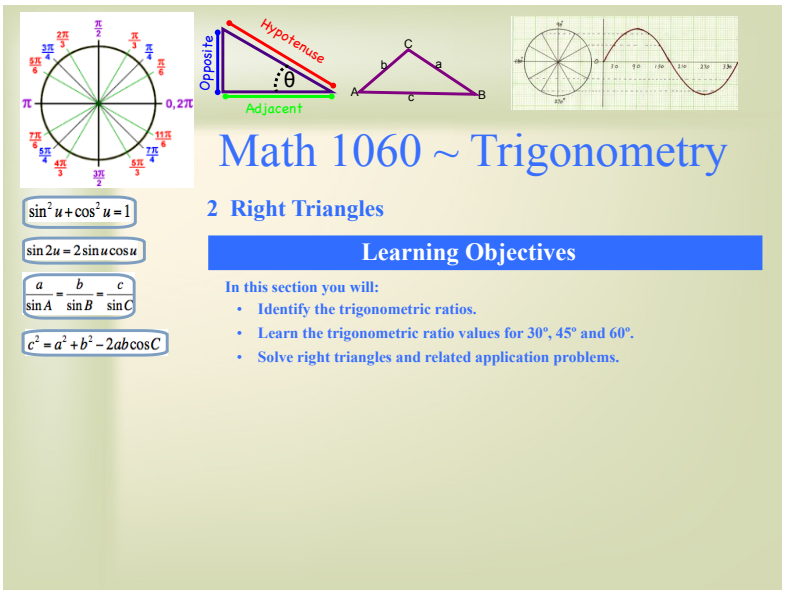

<u>Similar Triangles</u>

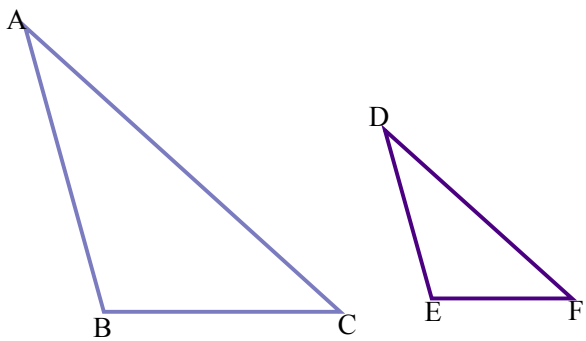

Two triangles are similar if they have the same shape, more specifically, if their corresponding angles are congruent. Additionally two triangles are similar if and only if their corresponding sides are proportional.

Trigonometric Ratios

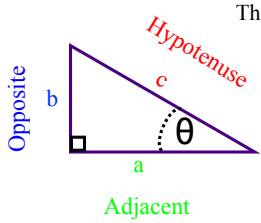

Consider this generic right triangle with angle θ.

The six trigonometric ratios are:

- $\sin(\theta) = \dfrac{opposite}{hypotenuse} = \dfrac{b}{c}$
- $\cos(\theta) = \dfrac{adjacent}{hypotenuse} = \dfrac{a}{c}$
- $\tan(\theta) = \dfrac{opposite}{adjacent} = \dfrac{b}{a}$
- $\cot(\theta) = \dfrac{adjacent}{opposite} = \dfrac{a}{b}$
- $\sec(\theta) = \dfrac{hypotenuse}{adjacent} = \dfrac{c}{a}$
- $\csc(\theta) = \dfrac{hypotenuse}{opposite} = \dfrac{c}{b}$

Important properties of the trigonometric ratios:

a. For all right triangles with the same acute angle θ, because they are similar, the values of the resulting trigonometric ratios of θ will be identical.

b. Cosecant, secant and cotangent are reciprocal ratios of sine, cosine and tangent respectively.

Ex 1:

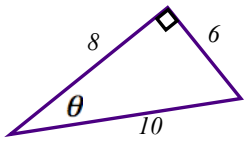

Find the six trigonometric ratios for the angle, θ.

Ex 2:

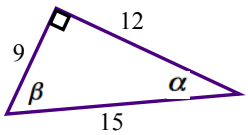

Verify that this triangle is similar to the one in example 1 and find the six trigonometric ratios for the angle which corresponds to θ.

Pythagorean Theorem

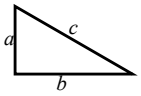

The square of the hypotenuse in a right triangle is equal to the sum of the squares of the two shorter sides. For example, in this right triangle, with hypotenuse c

$c^2 = a^2 + b^2$.

Trigonometric Ratios of 30º, 60º, 90º Triangles

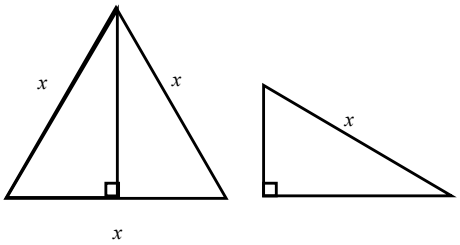

We begin with an equilateral triangle and cut it in half.

$\sin 30° =$

$\cos 30° =$

$\tan 30° =$

$\sec 30° = \dfrac{1}{\cos 30°} =$

$\csc 30° = \dfrac{1}{\sin 30°} =$

$\cot 30° = \dfrac{1}{\tan 30°} =$

Trigonometric Ratios of 45º, 45º, 90º Triangles

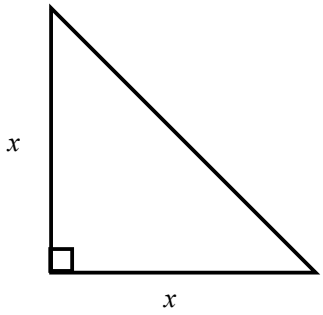

$\sin 45° =$

$\cos 45° =$

$\tan 45° =$

$\sec 45° = \dfrac{1}{\cos 45°} =$

$\csc 45° = \dfrac{1}{\sin 45°} =$

$\cot 45° = \dfrac{1}{\tan 45°} =$

θ	$\sin\theta$	$\cos\theta$	$\tan\theta$
30°	$\frac{1}{2}$	$\frac{\sqrt{3}}{2}$	$\frac{\sqrt{3}}{3}$
45°	$\frac{\sqrt{2}}{2}$	$\frac{\sqrt{2}}{2}$	1
60°	$\frac{\sqrt{3}}{2}$	$\frac{1}{2}$	$\sqrt{3}$

Ex 3:

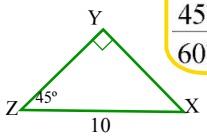

Find the missing parts of these right triangles.

a) $x =$ b) $z =$

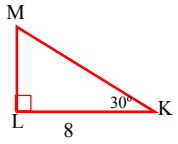

c) $k =$ d) $l =$

e) $t =$ f) $\sin\theta =$

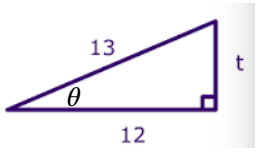

g) $\sec\theta =$ h) $\tan\theta =$

<u>Angle of inclination</u>

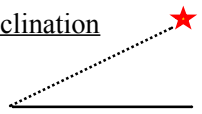

<u>Angle of depression</u>

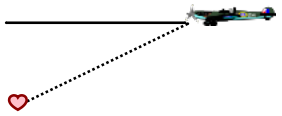

Ex 4: The angle of inclination from a point on the ground 40 feet from the base of a tower is 60º. How tall is the tower?

Ex 5: If a 50-foot tight-rope from the corner of the top of a building meets the ground at an angle of 45º, how tall is the building?